Ecrivez les instructions Logo permettant d'obtenir les figures ci-dessous :

Carré de coté 100	***triangle équilatéral de coté 150***	***Etoile de coté 200***	***Hexagone de coté 100***
programme	***programme***	***programme***	***programme***
----------	----------	----------	----------
----------	----------	----------	----------
----------	----------	----------	----------
----------	----------	----------	----------
----------	----------	----------	----------
		----------	----------
		----------	----------

<u>Exercices facultatifs</u>:

Figure A	***Figure B***	***Figure C***
……	……	……
……	……	……
……	……	……
……	……	……
……	……	……
……	……	……
……	……	……
……	……	……

Created with nitroPDF professional
download the free trial online at nitropdf.com/professional